Sachaufgaben (Multiplikation und Division)

Name: Klasse: Datum:

1

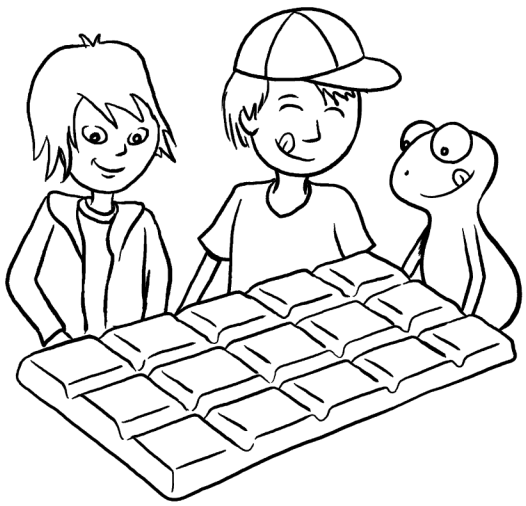

Finde eine Aufgabe. Notiere auch die Umkehraufgabe.

____ · ____ = ____

____ : ____ = ____

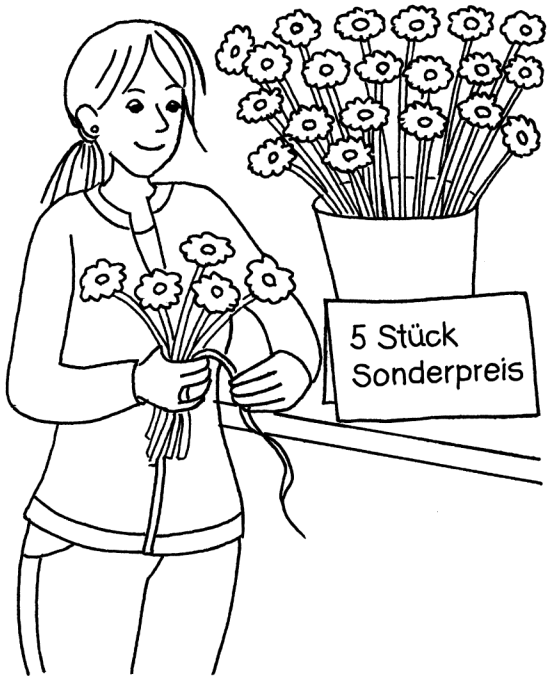

____ · ____ = ____

____ : ____ = ____

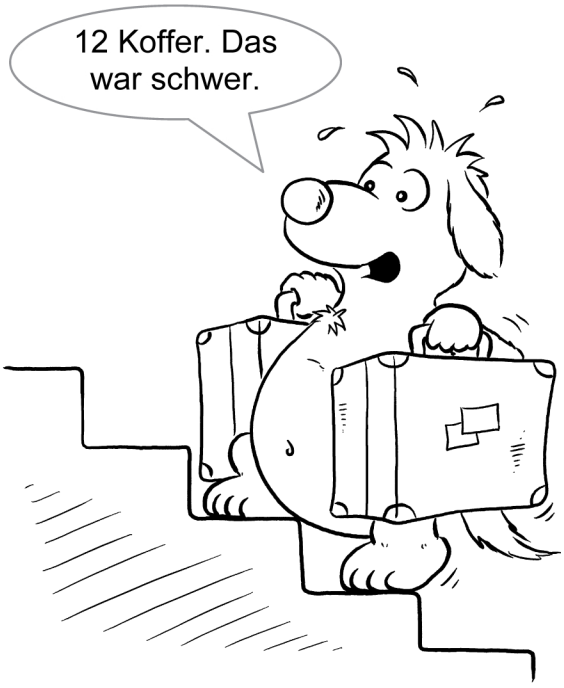

____ · ____ = ____

____ : ____ = ____

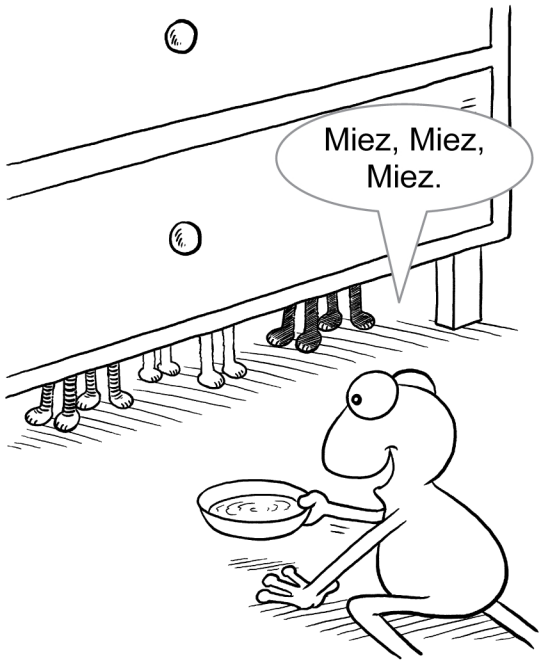

____ · ____ = ____

____ : ____ = ____

Illustration: Angelika Citak, Wipperfürth; Oliver Eger, Augsburg

© Ernst Klett Verlag GmbH, Stuttgart 2014. Von dieser Kopiervorlage ist die Vervielfältigung für den eigenen Unterrichtsgebrauch gestattet.